The Dawood Foundation's Magnifi Science CENTRE

Name: _____ Class: _____

Shape Sudoku

1.

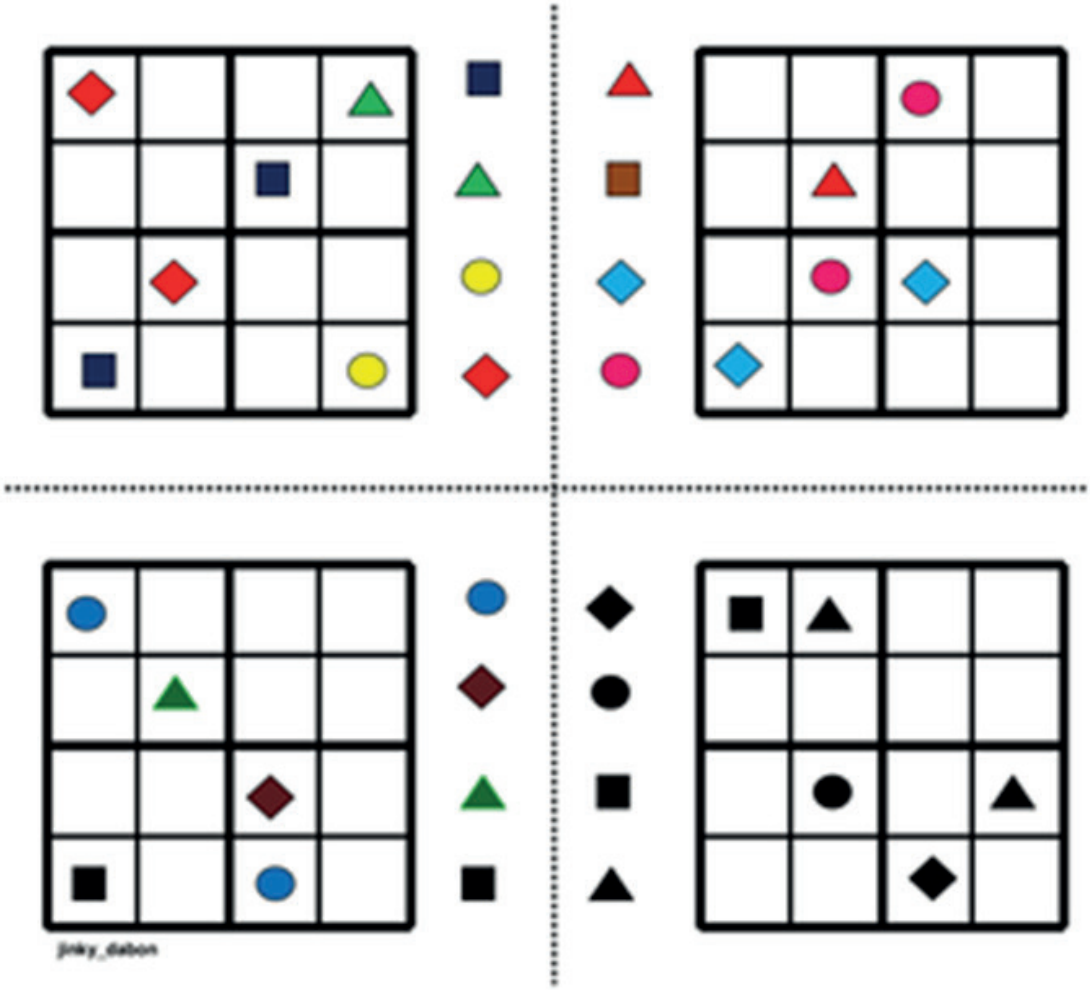

Every 2 x 2 square must include all shapes of ■, ▲, ◆ and ●. This means each block should contain one of these shapes only. The same rules are applicable for each row and column.